15TH ASIAN PHYSICS OLYMPIAD
11 - 18 MAY 2014, SINGAPORE

Question 1

(a)

(b) Which of the following explains ultimately why angular momentum is not conserved along the lower branches of the Hadley circulation?
Tick the correct answer(s). There can be more than one correct answer.

☐ I
☐ II
☐ III
☐ IV

(c)

Hence, which hemisphere below has a stronger atmospheric jet stream?

☐ I
☐ II
☐ III

(d)

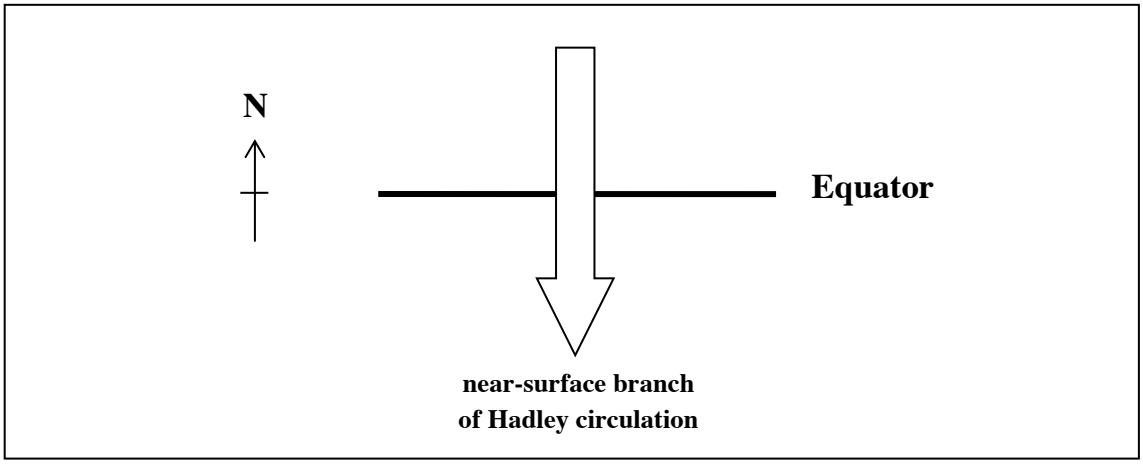
N
Equator
near-surface branch
of Hadley circulation

(e)

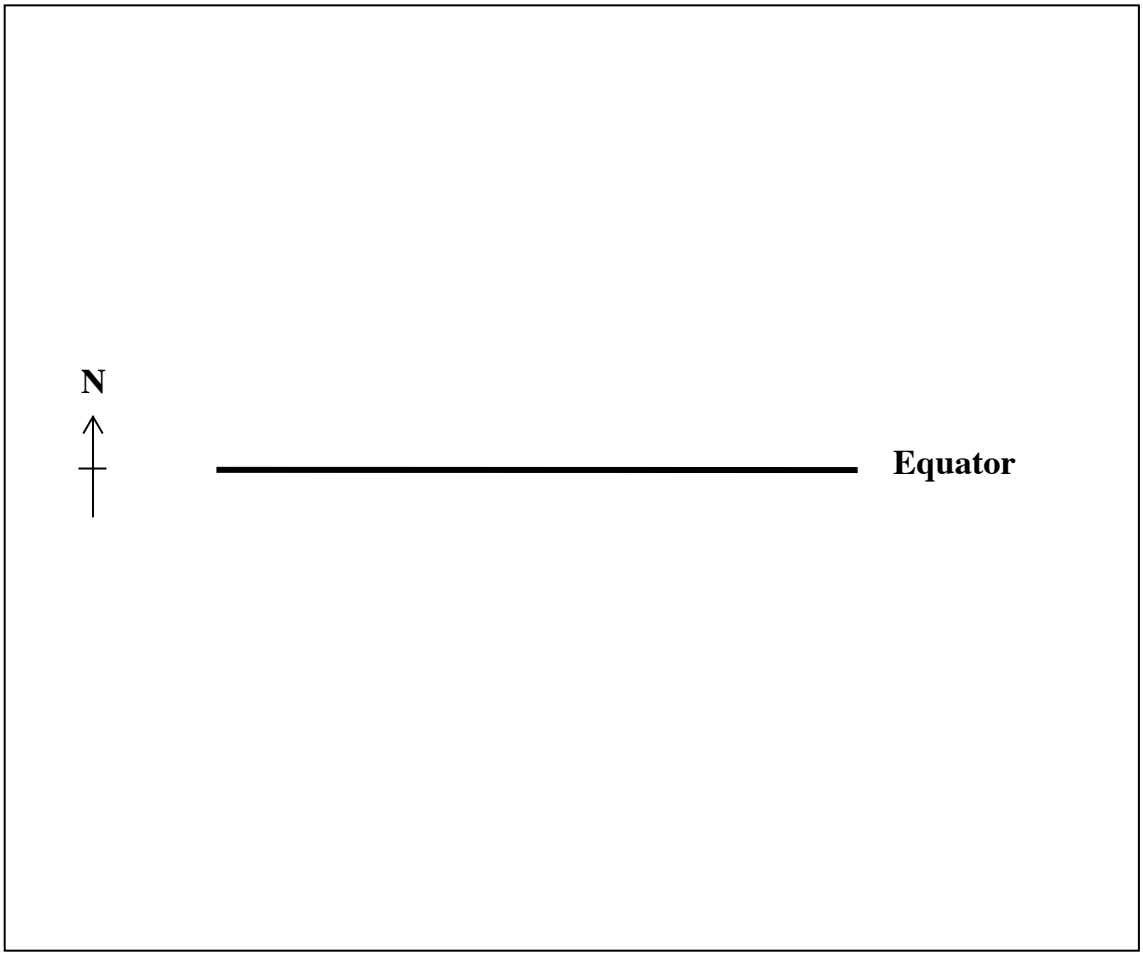
N
Equator

(f)

(g)

(h)

(i) (A)

(i) (B)

(j)

(k)

(l) Which of the following statements explains why ε is less than the ideal value? Tick the correct answer(s). There can be more than one correct answer.

☐ I
☐ II
☐ III
☐ IV