Preliminary Problems

These basic problems should be approachable if you understand the core material in Halliday, Resnick, and Krane. If you can solve at least 75% of these completely and correctly, you're ready to start the main problem sets. Work carefully: many of the problems are more subtle than they look. Answers are provided for most questions, so you can check your work; solutions are deliberately not provided, so that you have the chance to work them out for yourself.

1 Mechanics

These problems can be solved using the material in chapters 1 through 17 of Halliday and Resnick.

[2] **Problem 1.** As a warmup, take the Force Concept Inventory test. This should take no longer than 30 minutes. You do not have to justify your answers; just list them.

[1] **Problem 2.** A sewage worker is using a ladder inside a large, frictionless, horizontal circular aqueduct. The ladder is of the same length as the diameter of the aqueduct.

(a) First the ladder is placed perfectly vertically and the worker climbs to the midpoint. Draw a free body diagram indicating all forces on the ladder, and their names. Do the forces balance?

(b) Now suppose the ladder is placed perfectly horizontally and the worker hangs statically from the midpoint. Draw a free body diagram indicating all forces on the ladder, and their names. Do the forces balance? If so, show this explicitly. If not, what happens next?

[1]

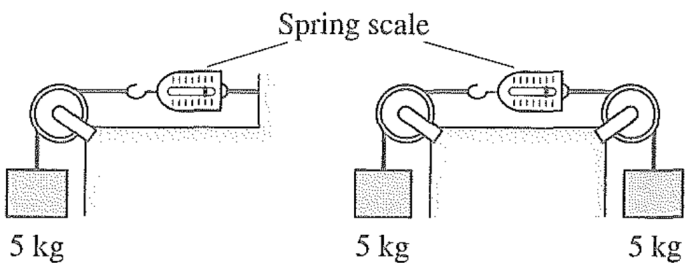

Problem 3. Consider the two following setups involving pulleys and spring scales. Treat the ropes, spring scales, and pulleys as massless and the pulleys as frictionless. Model the pulleys as uniform discs with masses of 5 kg which are fixed by a rigid support.

(a) Draw a free-body diagram for the second setup, showing all external forces on the spring scale.

(b) What are the readings on the two spring scales?

(c) Draw a free-body diagram for the first setup, showing and naming all external forces on the pulley. In particular, what is the magnitude of the force between the pulley and the rope?

(d) What is the magnitude of the force that must be provided by the support?

[1] **Problem 4.** A projectile is thrown upward and passes a point A and a point B a height h above. Let T_A be the time interval between the two times the projectile passes point A, and define T_B similarly.

(a) Show that g can be measured as

$$g = \frac{8h}{T_A^2 - T_B^2}.$$

(b) This procedure probably looks a little contrived. Why is it better than doing something simpler, such as just dropping the ball and using $\Delta y = gt^2/2$?

[1]

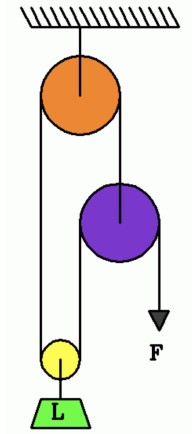

Problem 5. Consider the following system of massless pulleys and string, called a "fool's tackle".

If the load L has mass m, find the force F needed to keep the system static.

[2] **Problem 6.** Consider a projectile launched with speed v at an angle θ from the horizontal on a flat plane.

(a) Find $y(x)$ and the ratio of the range to the maximum height.

(b) What is the maximum θ for which the projectile is always moving away from the thrower?

[2]

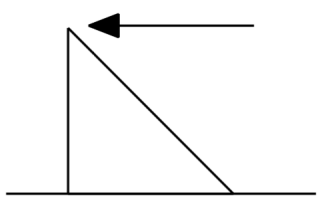

Problem 7. A wooden isosceles right triangle with uniform mass density is placed on a table, and a force is applied as shown.

The force is gradually increased until the triangle begins to tip over without sliding. The force is then removed. Next, the surface is inclined with angle θ. For what range of θ can you be certain the triangle will not slide down the incline?

[1]

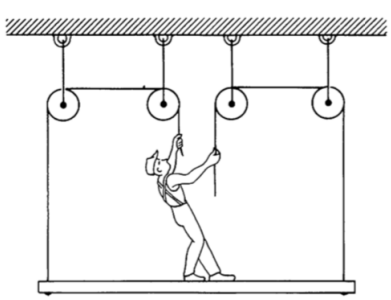

Problem 8. A painter of mass M stands on a platform of mass m as shown.

He pulls each rope down with force F, and accelerates upward with acceleration a. Find a.

[3] **Problem 9.** A small block lies at the bottom of a spherical bowl of radius R.

(a) Find the period of small oscillations, assuming no friction. Can you give an intuitive explanation of the simplicity of your answer?

(b) What is the period if the block is replaced with a small uniform ball, with sufficient friction to roll without slipping?

(c) Now suppose the block moves in a circle, staying a constant height $h \ll R$ above the bottom of the bowl. Find the period of the motion, assuming no friction.

(d) Again, find the period if the block is replaced with a small uniform ball, with sufficient friction to roll without slipping.

(e) Now consider part (c) again. Suppose that at some moment, the speed of the block is instantaneously increased by a small amount. Qualitatively describe the subsequent motion, e.g. sketch what a top-down view would look like. What if h is not small?

[2] **Problem 10.** A car accelerates uniformly from rest. Initially, its door is slightly ajar. Calculate how far the car travels before the door slams shut. Assume the door has a frictionless hinge, a uniform mass distribution, and a length L from front to back.

[2] **Problem 11.** Two diametrically opposite points on a ring of mass M and radius R are marked out. The ring is placed at rest on a frictionless floor. An ant of mass m starts at one point, then walks horizontally along the ring to the other. Through what total angle does the ring turn?

[2] **Problem 12.** A baseball player holds a bat, modeled as a uniform rigid rod, horizontally at one of its ends. Usually, when the baseball hits the bat, the player will feel a sharp jolt in their hands as the bat recoils. This can be avoided if the baseball hits the "sweet spot". Where is it?

[2]

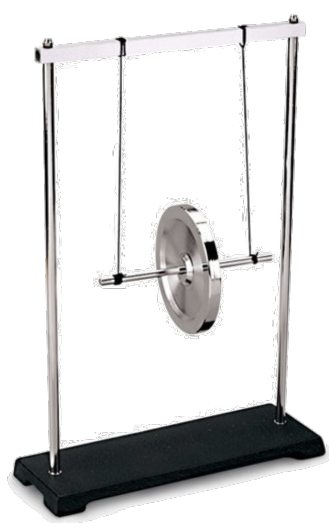

Problem 13. Maxwell's wheel is a toy which demonstrates the principle of conservation of energy.

It consists of a uniform disc of mass M and radius R, with a massless axle of radius r. If the wheel is released from rest, it falls downward, in such a way so that the strings supporting it are always perfectly vertical. Find the acceleration.

[3] **Problem 14.** A cue ball is a uniform sphere of radius R.

(a) Find the height at which the cue ball must be hit horizontally so that it immediately begins rolling without slipping.

(b) Skillful players can hit the cue ball so that it begins moving forwards, but then ends up moving backwards. Model the hit as an instantaneous impulse applied at an arbitrary point on the back half of the cue ball, in an arbitrary direction. For what impulses will this trick work? You can treat the situation as two-dimensional; justify your answer carefully.

[4]

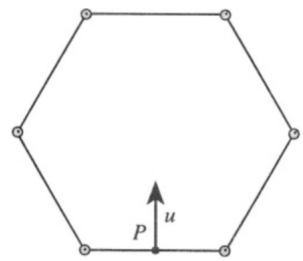

Problem 15. Six identical uniform rods, fastened at their ends by frictionless pivots, form a regular hexagon and lie on a frictionless surface.

A blow is given at a right angle to the midpoint of the bottom rod. Immediately afterward, the bottom rod has velocity u, as shown. Find the speed of the opposite rod at this moment.

[2]

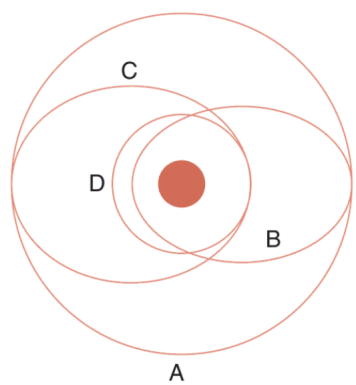

Problem 16. Several possible elliptical orbits of a satellite are shown below.

(a) Which orbit has the most angular momentum?

(b) Which orbit has the highest total energy?

(c) On which orbit is the largest speed acquired?

In all cases, justify your answer carefully.

[2]

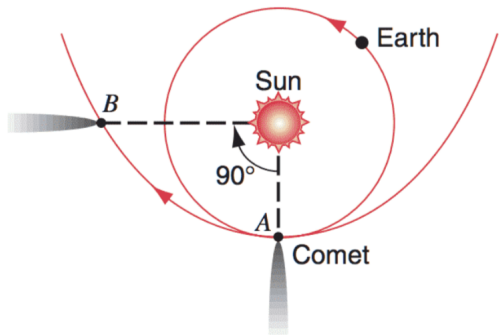

Problem 17. A comet passes by Sun as shown, in a parabolic path.

How long, in years, does the comet take to get from point A to point B? (Hint: if you apply Kepler's laws and properties of conics, this problem can be done with almost no computation.)

[2] **Problem 18.** Because of the rotation of the Earth, the line of a plumb bob will not align with the local gravitational field. Find the (small) angle of deviation between them as a function of the latitude θ, the gravitational acceleration g, the radius R of the Earth, and its angular velocity ω.

[2] **Problem 19.** You should be comfortable with setting up multiple integrals. Consider a cylindrical shell whose axis of symmetry is the z-axis. It has non-uniform mass per unit area $\sigma(\phi, z)$ in cylindrical coordinates, and the shell has radius a and height h, with the bottom edge at $z = 0$.

(a) Write down an integral that gives the total mass of the shell.

(b) Write down an integral that gives the moment of inertia of the shell about the z-axis.

(c) How would these results change if we had a solid cylinder with mass per unit volume $\rho(\phi, z, r)$?

[2] **Problem 20.** An entrepreneur proposes to propel the Earth through space by attaching many balloons to one side of it with ropes. The balloons will experience a buoyant force, which will create a tension in the ropes. Now consider the forces on the solid Earth. Because the atmospheric pressure on the surface is uniform, the only net force on the Earth is from the tension, so the Earth will get propelled.

Is this correct? If you think it is, explain why momentum conservation isn't violated. If you think it isn't, identify the specific force acting on the solid Earth that cancels the tension force.

2 Problem Solving Skills

You should be able to start these questions without any background reading. However, for some fun background on estimation, see *Guesstimation: Solving the World's Problems on the Back of a Napkin*. For practical tips for real experiments, see chapter 7 of *Physics Olympiad: Basic to Advanced Exercises*.

[2] **Problem 21.** Argon atoms are special because they stay in the atmosphere for a very long time. They are not recycled like oxygen and nitrogen. An average breath inhales around 0.5 L of air and people breath on average around once every five seconds. Air is about 1% argon and has density $1.2\,\mathrm{kg/m^3}$. Assume all air particles have a mass of approximately $5 \times 10^{-26}\,\mathrm{kg}$. Take the atmosphere to have constant density and be around 20 km thick. The radius of the Earth is $6.4 \times 10^6\,\mathrm{m}$.

(a) Estimate the total number of distinct argon atoms inhaled by Galileo throughout their life.

(b) Assuming the atmosphere has been uniform mixed since then, estimate the number of argon atoms in each of your breaths that were once in Galileo's lungs.

[3] **Problem 22.** The acceleration due to gravity can be measured by measuring the time period of a simple pendulum. However, it can be challenging to get an accurate result.

(a) Suppose you constructed a pendulum using regular household materials. Name at least five sources of possible experimental error in your calculated value of g. How would you make the pendulum and perform the measurements to minimize these sources of error?

(b) Make an actual pendulum yourself and carry out the measurement. Describe your experimental procedure and show your data. Estimate as many of the sources of experimental error identified in part (a) as you can, and using them, give a value of g with a reasonable uncertainty.

(c) If you had \$1,000 and a week to do plenty of measurements, how would you go about it? How precise a result do you think you could get? What would be the dominant sources of uncertainty remaining?

[2] **Problem 23.** Blackbody radiation is an electromagnetic phenomenon, so the radiation intensity depends on the speed of light c. It is also a thermal phenomenon, so it depends on the thermal energy $k_B T$, where T is the object's temperature and k_B is Boltzmann's constant. And it is a quantum phenomenon, so it depends on Planck's constant h.

(a) Using the relation $E = hf$, find the dimensions of h.

(b) Using dimensional analysis, show that the power emitted by the blackbody per unit area, called the radiation intensity I, obeys $I \propto T^4$, and find the constant of proportionality up to a dimensionless constant.

(c) How would the result change in a world with d spatial dimensions?

(d) The result you derived in part (b) is known as the Stefan–Boltzmann law. But if it can be derived with pure dimensional analysis, without needing any detailed calculations or experimental data at all, then why is it considered a law at all? Isn't it obvious?

3 Electromagnetism

These problems can be solved using the material in chapters 25 through 38 of Halliday and Resnick.

[2] **Problem 24.** As a warmup, take the Conceptual Survey of Electricity and Magnetism test. This should take no longer than 1 hour. You do not have to justify your answers; just list them.

[2]

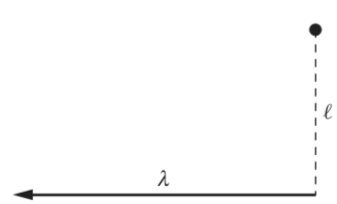

Problem 25. A half-infinite line has linear charge density λ.

(a) Find the electric field at a point that is "even" with the end, a distance ℓ from it, as shown.

(b) You should find the direction of the field is independent of ℓ. Explain why.

(c) Sketch the electric field lines everywhere.

[2] **Problem 26.** Some basic tasks involving intuition for vector fields.

(a) Consider the vector field

$$\mathbf{v} = 2\hat{\mathbf{x}} + x\hat{\mathbf{y}}.$$

Sketch some field vectors at regular points. Then, on a separate sketch, draw some field lines.

(b)

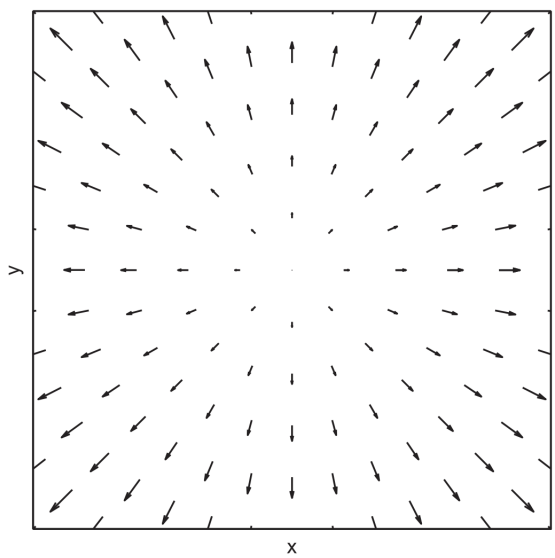

Some electric field vectors in a certain situation are shown below.

Sketch a corresponding field line diagram. Then, give a mathematical expression that could describe this field, and a physical situation which could produce it.

(c)

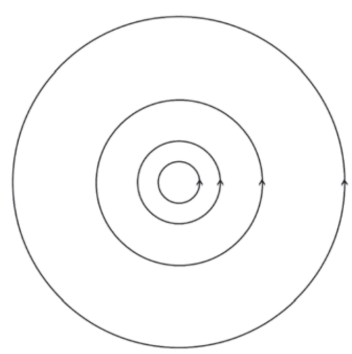

The electric field lines in another situation are shown below.

Sketch a corresponding set of field vectors at regular points. Then, give a mathematical expression that could describe this field, and a physical situation which could produce it.

[3] **Problem 27.** A parallel plate capacitor of capacitance C is placed in a region of zero electric field. The first plate is given total charge Q_1 and the second plate is given total charge Q_2. Let the plates have area A and separation d, where $A \gg d^2$.

(a) Each of the plates has an inner and outer surface. Using Gauss's law, find the total charge on each of these four surfaces.

(b) Find the potential difference between the plates.

(c) Find the force between the plates.

(d) In addition to the force between the plates found in part (c), there is a contribution to the internal stress (force per unit area) within each plate due to the charges on its two surfaces. Find this part of the stress for each plate, and assuming $Q_1 > Q_2 > 0$, indicate whether it is tension or compression.

[3]

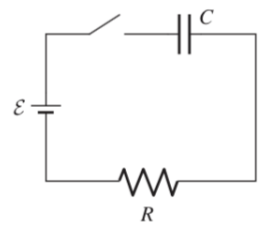

Problem 28. A battery is connected to an RC circuit as shown.

The switch is initially open, and the charge on the capacitor is initially zero. The switch is closed at $t = 0$.

(a) Solve for the charge on the capacitor as a function of time.

(b) Solve for the power dissipated in the resistor as a function of time.

(c) What is the total energy dissipated in the resistor over all time? Can you find a simple way to derive this result?

(d) Suppose that the emf $\mathcal{E}(t)$ supplied by the battery can be adjusted freely over time, and the capacitor must be given a total charge Q by the time $t = T$. Sketch the profile $\mathcal{E}(t)$ that maximizes the efficiency of this process, i.e. the ratio of the energy stored in the capacitor to the energy output by the battery, and find this efficiency.

[2] **Problem 29.** In this problem we estimate the maximum firing speed of a human neuron. Model a human cell simply as a sphere of radius 10^{-6} m.

(a) It has been measured that $1\,\text{cm}^2$ of cell membrane has a resistance of $1000\,\Omega$. Estimate the resistance of a single human cell.

(b) Estimate the capacitance of a single human cell, treating the two sides of the membrane as capacitor plates. You will have to estimate the thickness of the cell membrane.

(c) By modeling the cell as an RC circuit, estimate the maximum firing speed of a human neuron. Is this a reasonable result? If yes, how do you know? If not, how could this model be refined?

[2] **Problem 30.** An infinite solenoid with radius b has n turns per unit length. The current varies in time according to $I(t) = I_0 \cos \omega t$. A ring with radius $r < b$ and resistance R is centered on the solenoid's axis, with its plane perpendicular to the axis.

(a) What is the induced current in the ring?

(b) A given little piece of the ring will feel a magnetic force. For what values of t is this force maximum? At this moment, sketch the electric field everywhere.

(c) What is the effect of the force on the ring? That is, does the force cause the ring to translate, spin, etc.?

(d) If the current is driven by the AC power from a wall outlet, which has frequency 60 Hz in America, the ring will emit a humming sound. What is the frequency of this sound?

[2] **Problem 31.** A long, insulating cylinder with radius r and uniform surface charge density σ on its outer surface rotates about its symmetry axis with angular velocity ω.

(a) Find the magnetic field everywhere.

(b) A wire is connected to a point on the cylinder, with the other end on the axis of rotation. The wire rotates along with the cylinder. Show that the emf across the wire does not depend on the shape of the wire's path, and find this emf.

[2]

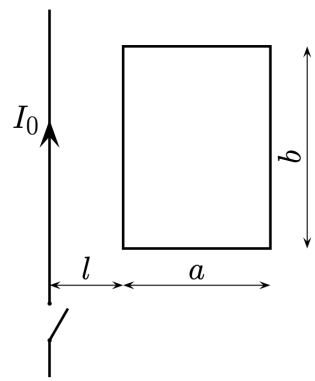

Problem 32. A rectangular loop of wire with dimensions a and b is placed with one side parallel to a long, straight wire carrying current I_0, at a distance l.

The resistance of the loop is R. The current in the long wire is quickly switched off.

(a) What is the net momentum p acquired by the loop?

(b) How is momentum conserved in this setup?

[1] **Problem 33.** A 120 V rms, 60 Hz line provides power to a 40 W light bulb. By what factor will the brightness change if a 10 μF capacitor is connected in series with the light bulb?

4 Thermodynamics

These problems can be solved using the material in chapters 21 through 24 of Halliday and Resnick.

[2] **Problem 34.** Two moles of a monatomic ideal gas are taken through the following cycle.

- The gas begins at point A with pressure P_0 and volume V_0.
- The gas is heated at constant volume until it doubles its pressure, reaching point B.

- The gas is expanded at constant pressure until it doubles its volume, reaching point C.
- The gas is cooled at constant volume until it halves its pressure, reaching point D.
- The gas is compressed at constant pressure until it halves its volume, returning to point A.

Assume that all processes are quasistatic and reversible.

(a) Draw the process on a PV diagram.

(b) Calculate the net work done by the gas during the cycle.

(c) Calculate the efficiency of the cycle.

(d) Calculate the change in entropy of the gas as the system goes from state A to state D.

[3] **Problem 35.** Deriving some basic results in thermodynamics.

(a) Starting from the first law of thermodynamics, derive the fact that PV^γ is constant in an adiabatic process.

(b) Using the ideal gas law, derive the total work done by a gas as it expands at constant temperature from volume V_1 to V_2, in terms of n, R, T, V_1, and V_2.

(c) Show that if a general gas, not necessarily ideal, satisfies the equation $PV = kU$, where U is the total internal energy, then PV^n is constant in an adiabatic process for some power n, and find n in terms of k.

(d) Does a monatomic ideal gas satisfy $PV = kU$? If so, what is k?

(e) Two Carnot engines operate with the same minimum and maximum pressures, temperatures, and volumes. One uses helium as its working substance, and the other uses air. (At the relevant temperatures, helium behaves like a monatomic gas.) Which one performs more work per cycle, and by what factor?

[1] **Problem 36.** A monatomic ideal gas is adiabatically compressed to 1/8 of its original volume. For each of the following quantities, indicate by what factor they change.

(a) The rms velocity v_{rms}.

(b) The mean free path λ.

(c) The average time between collisions τ for each gas molecule.

(d) The molar heat capacity C_v.

[2] **Problem 37.** A simple heat engine consists of a movable piston in a cylinder filled with an ideal monatomic gas. Initially the gas in the cylinder is at a pressure P_0 and volume V_0. The gas is slowly heated at constant volume until the pressure is $32P_0$. The gas is then adiabatically expanded until its pressure is P_0 again. Finally, the gas is cooled at constant pressure until its volume is V_0 again. Find the efficiency of the cycle.

[2] **Problem 38.** The total mass of a hot-air balloon (envelope, basket, and load) is 320 kg. Initially the air pressure inside and outside the envelope is 1.01×10^5 Pa and its density is $1.29\,\mathrm{kg/m^3}$. In order to raise the hot-air balloon, a gas burner is used to heat the air inside the balloon. The volume of the envelope filled with hot air is $650\,\mathrm{m^3}$. The molar mass of air is 29 g/mol. Treat the temperature of the air in the balloon as uniform.

(a) The balloon can either be tightly sealed, so that none of its air mixed with the outside air, or have a hole, so that its pressure equalizes with that of the outside air. For the purpose of generating lift, which is better?

(b) Assuming the better option has been taken, to what temperature must the air inside the balloon be heated to make the balloon begin to rise?

[3]

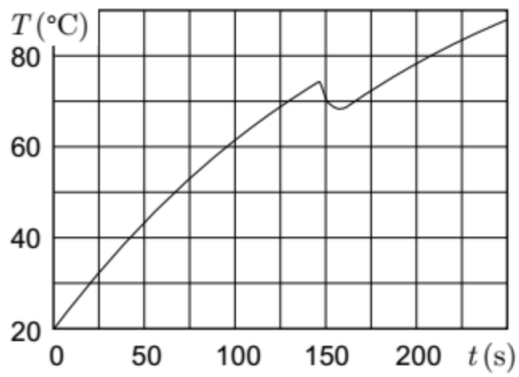

Problem 39. Water is heated in an electric kettle. At a certain moment of time, a piece of ice at temperature $T_0 = 0\,^\circ\mathrm{C}$ was put in the kettle. The figure below shows the water temperature as a function of time.

Find the mass of the ice if the heating power of the kettle is $P = 1\,\mathrm{kW}$. The latent heat of melting for ice is $L = 335\,\mathrm{kJ/kg}$, the heat capacity of water is $c = 4.2\,\mathrm{kJ/kg\,K}$, and the temperature of the room is $T_1 = 20\,^\circ\mathrm{C}$. (Hint: it's very easy to get an answer that's off by up to 50% if you're careless.)

5 Relativity and Waves

These problems can be solved using the material in chapters 18 through 20, and 39 through 44 of Halliday and Resnick.

[2] **Problem 40.** Two bombs lie on a train platform, a distance L apart. As a train passes by at speed v, the bombs explode simultaneously (in the platform frame) and leave marks on the train. Due to the length contraction of the train, we know that the marks on the train are a distance γL apart when viewed in the train's frame, because this distance is what is length-contracted down to the given distance L in the platform frame. How would someone on the train quantitatively explain why the marks are a distance γL apart, considering that the bombs are a distance of only L/γ apart in the train frame?

[1] **Problem 41.** An atom at rest with rest mass m radiates a photon with frequency ω. What is the rest mass of the atom afterward?

[3] **Problem 42.** A rope of linear mass density σ is hung between two poles, a distance L apart, and the middle of the wire sags a distance $d \ll L$ below the ends. Find the approximate frequencies

of standing waves on the rope. (Hint: you do not have to solve for the shape of the rope. As an intermediate step, it will be useful to consider torque balance on half of the rope.)

[3] **Problem 43.** A uniform string of length L and linear density ρ is stretched between two fixed supports. The tension in the string is T.

(a) Find the standing wave solutions and angular frequencies for the given boundary conditions.

(b) A very small mass m is now placed a distance ℓ from one end of the string. Find the change in the angular frequencies to first order in m, by using the fact that the average potential energy and average kinetic energy for each standing wave should remain equal.

(c) How would you go about finding the exact standing wave frequencies for this setup?

[2]

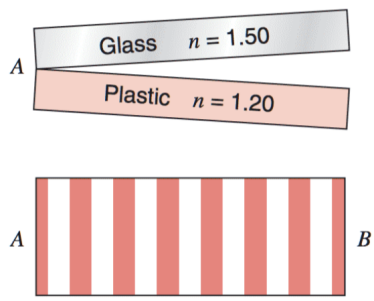

Problem 44. A perfectly flat piece of glass is placed over a perfectly flat piece of black plastic.

They touch at point A. Light of wavelength 600 nm is incident normally from above. The location of the dark fringes in the reflected light is shown above.

(a) How thick is the space between the glass and plastic at B?

(b) Water with $n = 1.33$ seeps into the region between the glass and the plastic. How many dark fringes are seen when all of the air has been displaced by water? The straightness and equal spacing of the fringes is an accurate test of the flatness of the glass.

(c) A setup like this one was used by the physicist Otto Wiener to measure the wavelength of light. When setting up the experiment, one must decide on the angle between the two objects. What are the advantages and disadvantages of making this angle smaller, for the purposes of measuring the wavelength?

[2]

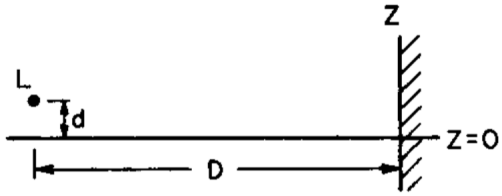

Problem 45. A point source of light L emitting a single wavelength λ is situated a distance d from an ideal mirror, at $z = 0$. A screen stands at the end of the mirror at distance $D \gg d$ from L.

Find the relative intensity of light on the screen as a function of z. (This setup is known as Lloyd's mirror.)